LUCKY CHARMS GRAPHING

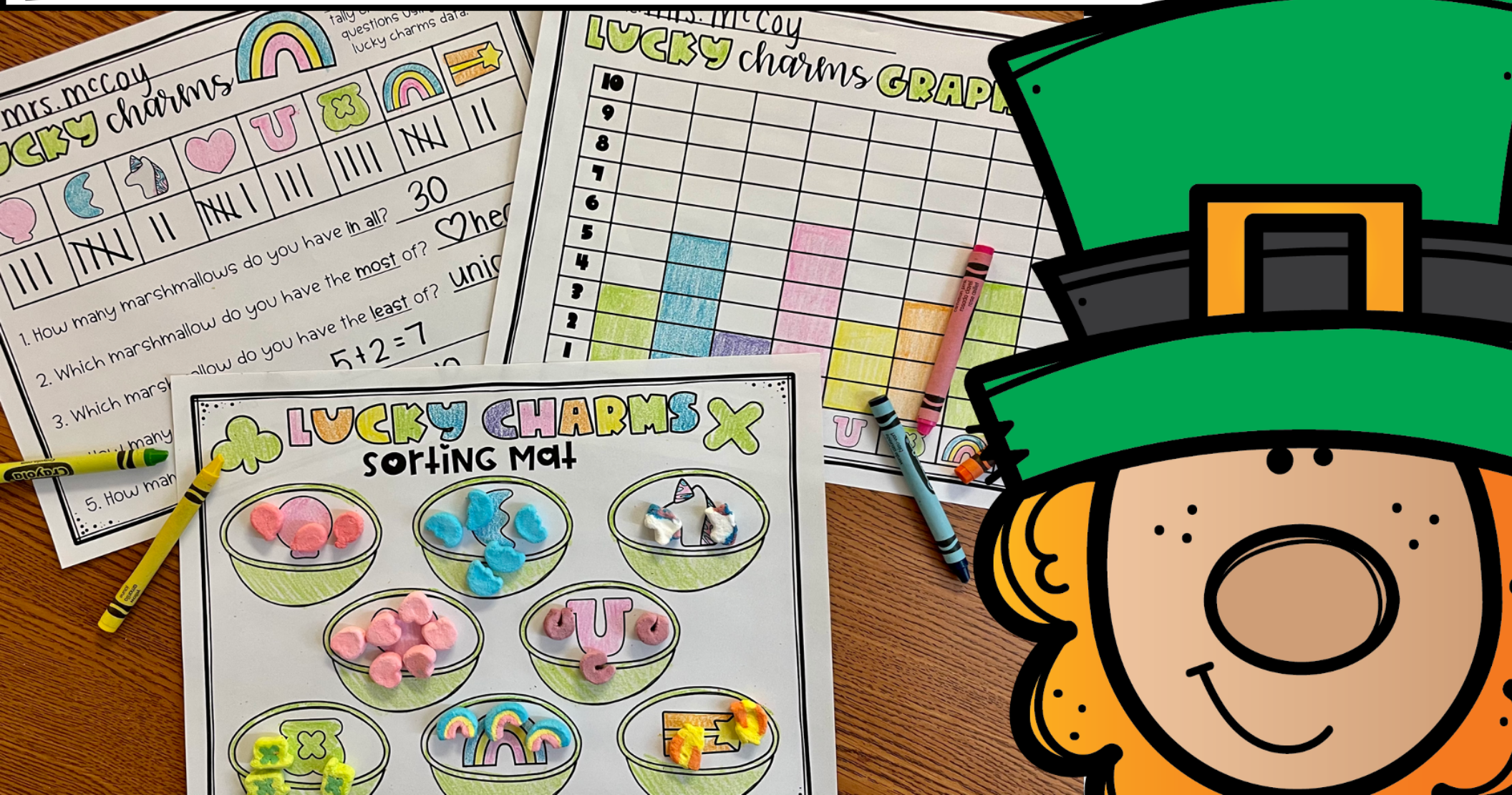

LUCKY CHARMS

sorting mat

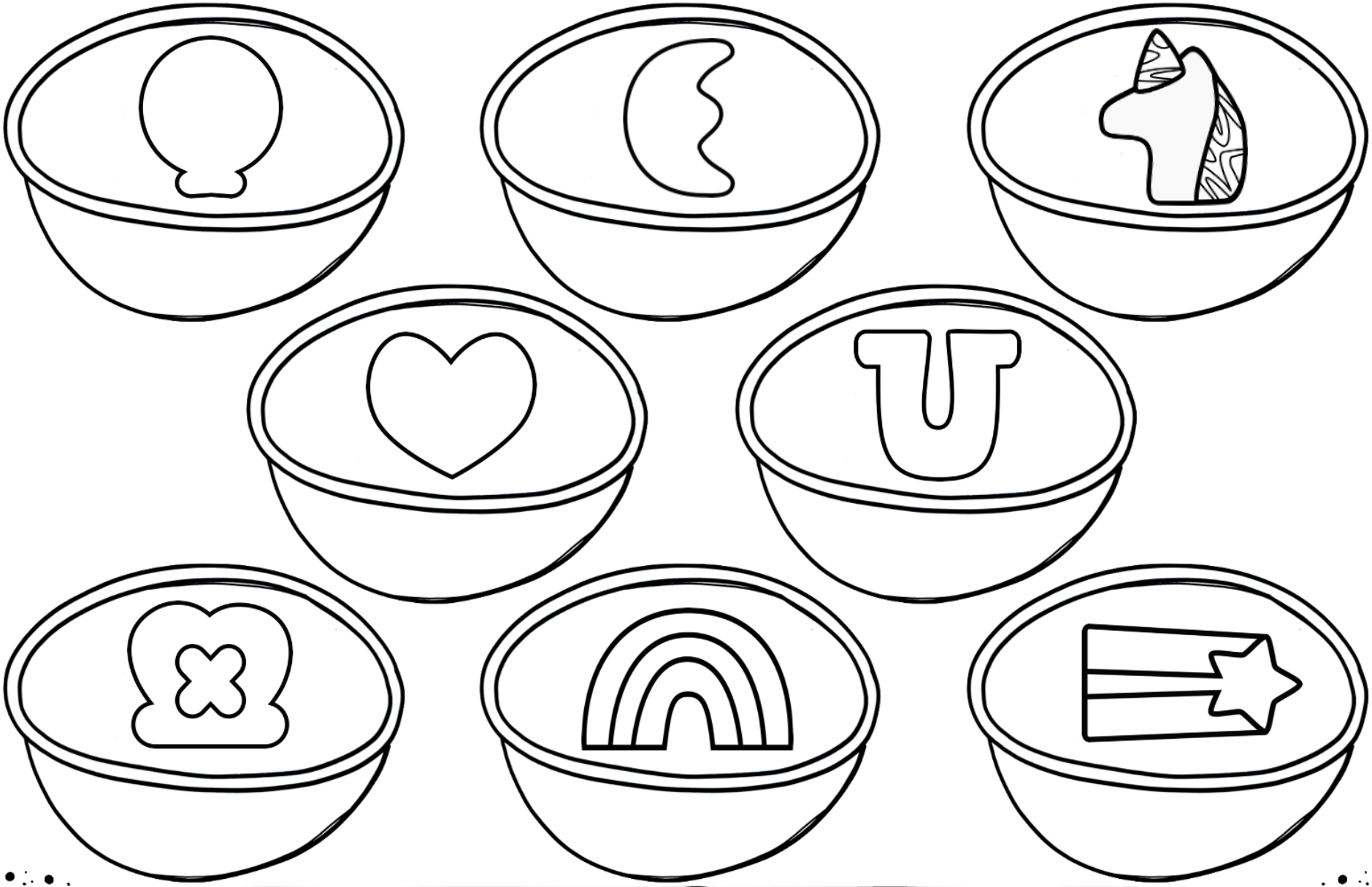

Name: _____

LUCKY charms GRAPH

10								
9								
8								
7								
6								
5								
4								
3								
2								
1								

Name: _____

LUCKY charms

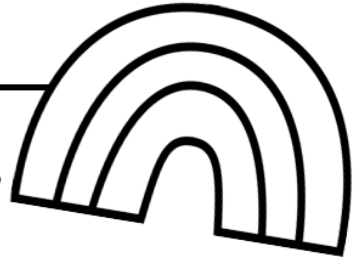

Directions: Use your lucky charms to answer the mystery math equations.

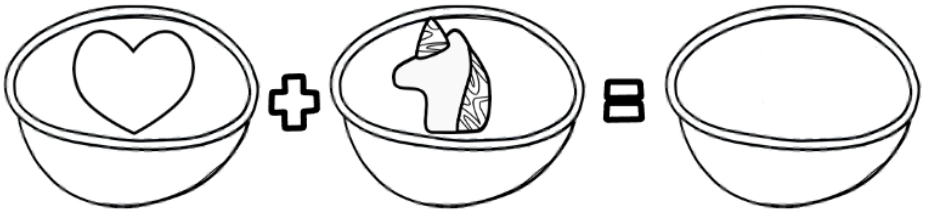

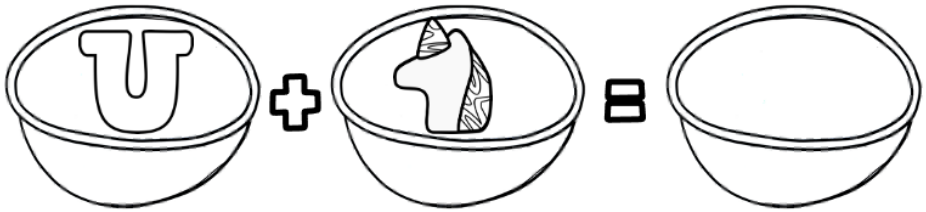

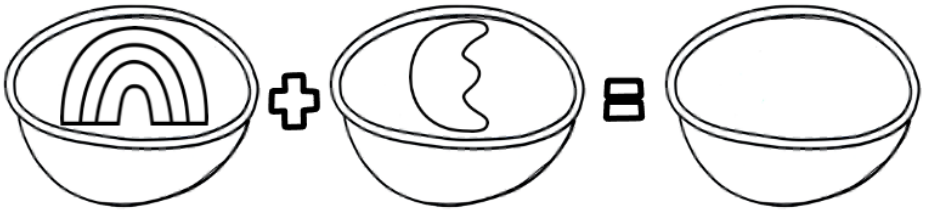

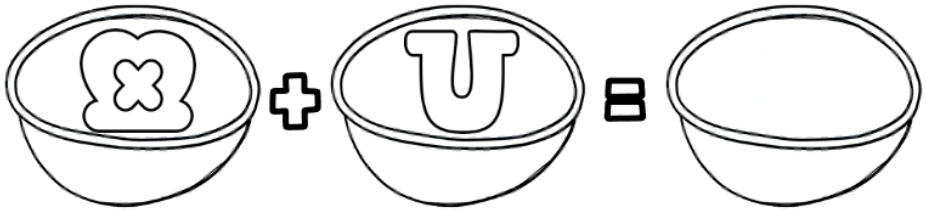

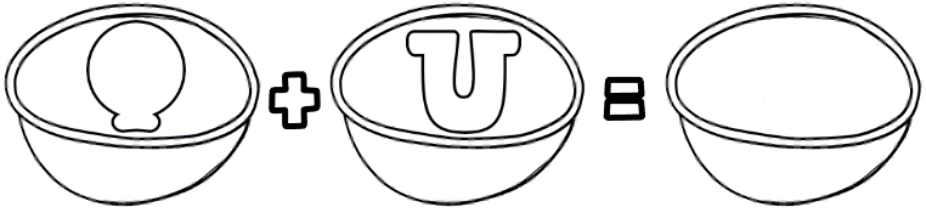

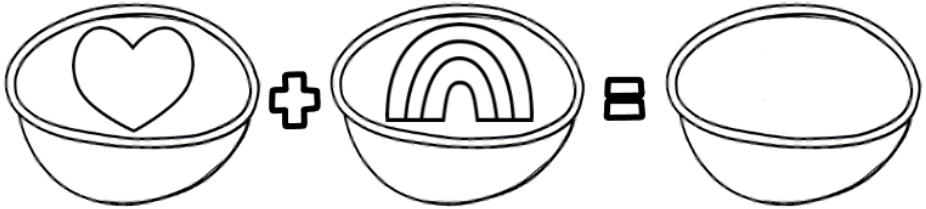

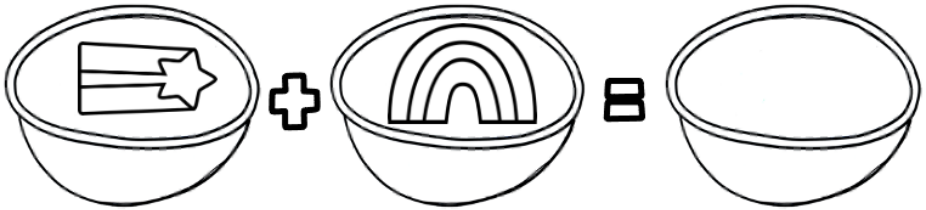

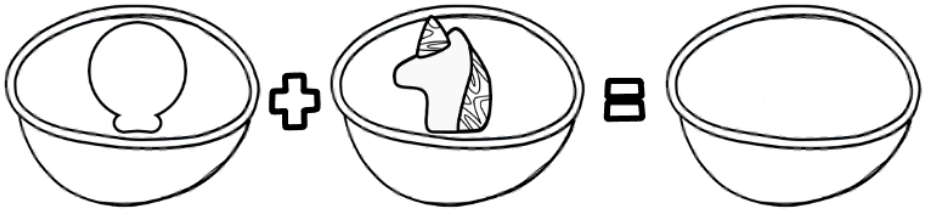

Name: _____

LUCKY charms

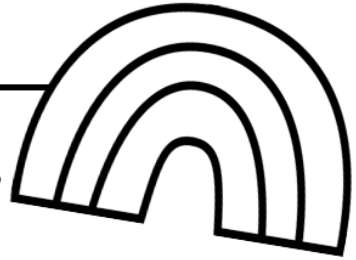

Directions: Complete the tally chart. Answer the questions using your lucky charms data.

1. How many marshmallows do you have **in all**? _____

2. Which marshmallow do you have the **most** of? _____

3. Which marshmallow do you have the **least** of? _____

4. How many 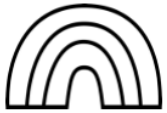 and 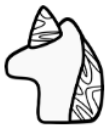 ? _____

5. How many 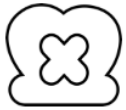 and 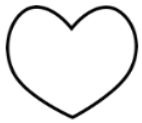 ? _____

Name: _____

LUCKY charms

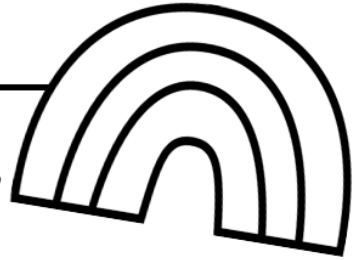

Directions: Complete the chart. Answer the questions using your lucky charms data.

1. How many marshmallows do you have **in all**? _____

2. Which marshmallow do you have the **most** of? _____

3. Which marshmallow do you have the **least** of? _____

4. How many 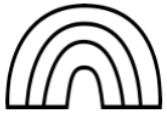 and 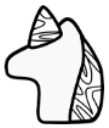 ? _____

5. How many 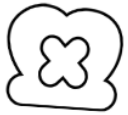 and 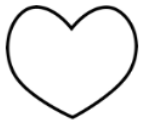 ? _____

LUCKY CHARMS

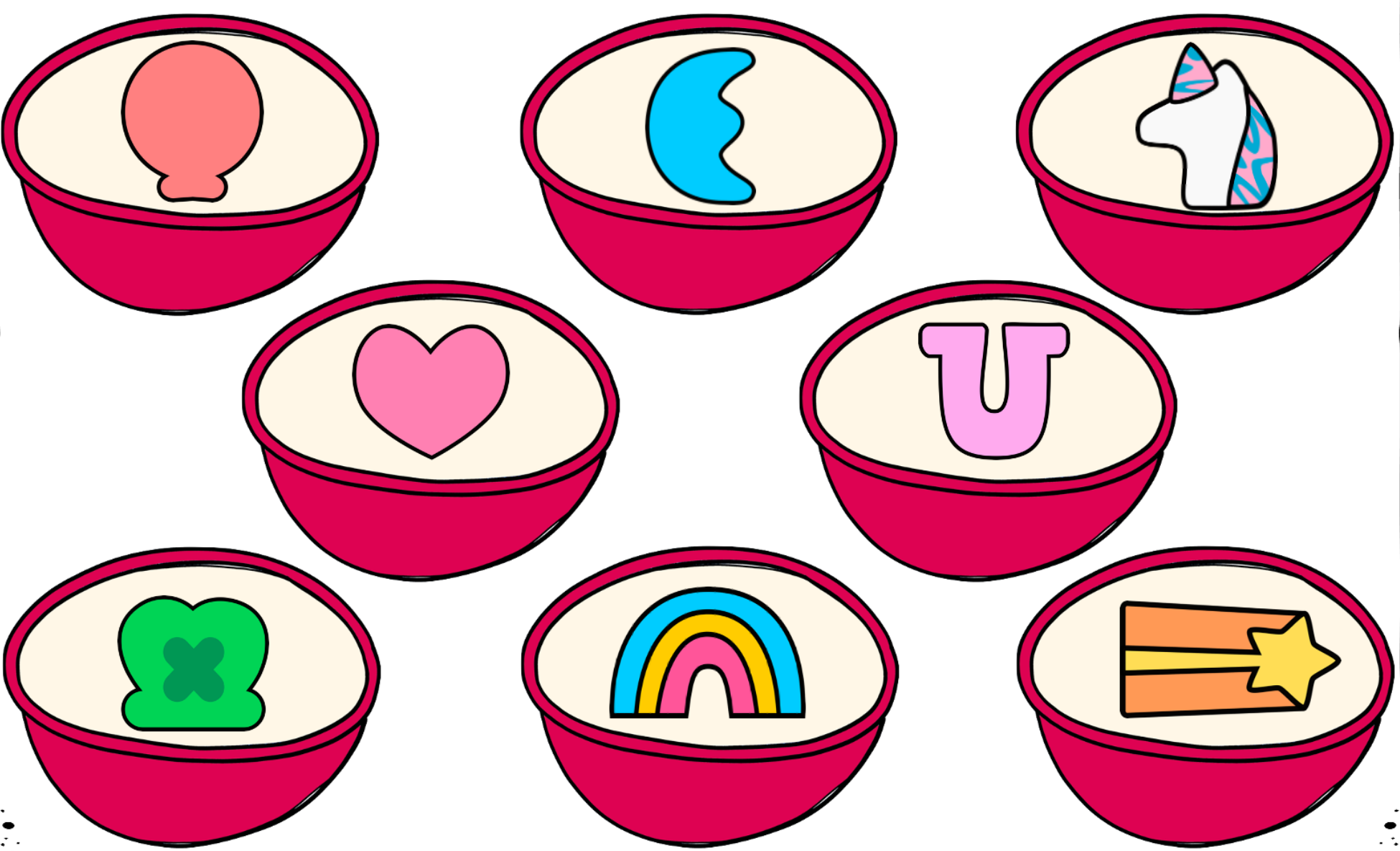

sorting mat

Name: _____

LUCKY charms GRAPH

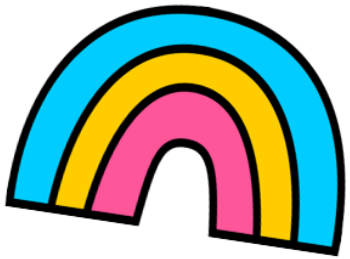

10								
9								
8								
7								
6								
5								
4								
3								
2								
1								
	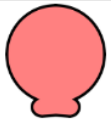	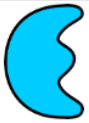	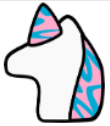	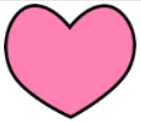	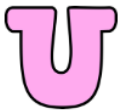	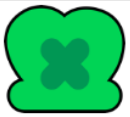	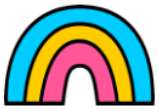	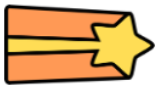

Name: _____

LUCKY charms

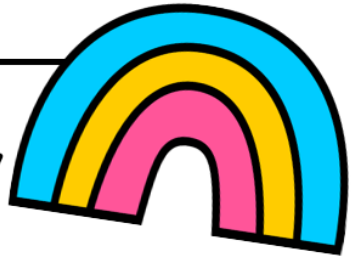

Directions: Use your lucky charms to answer the mystery math equations.

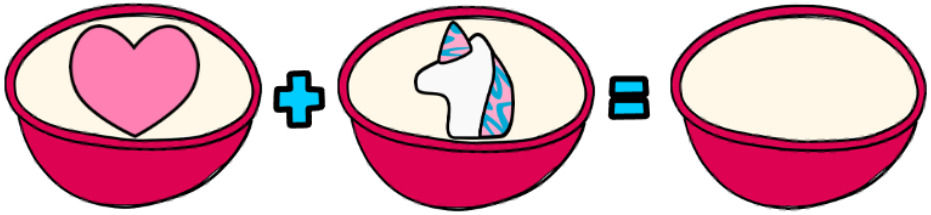

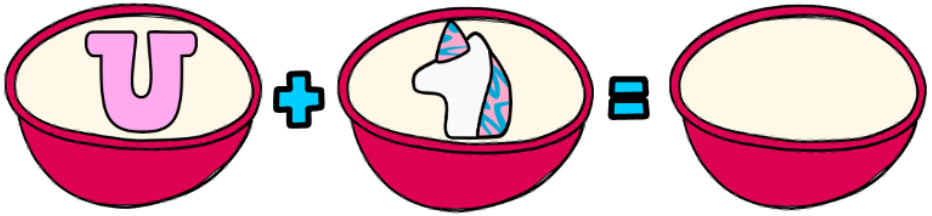

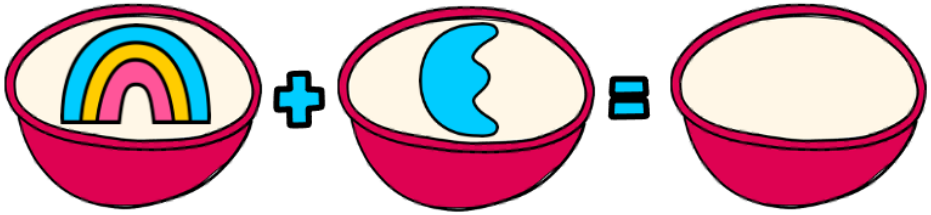

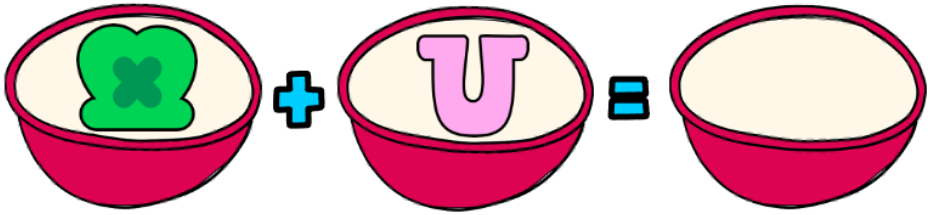

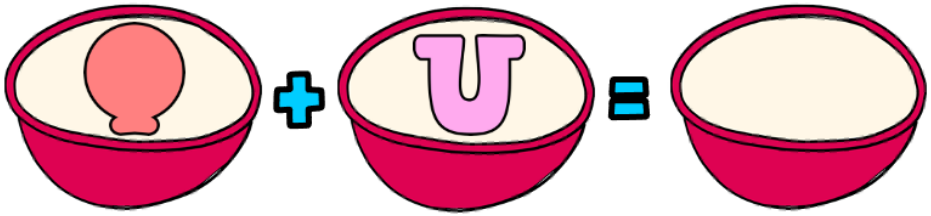

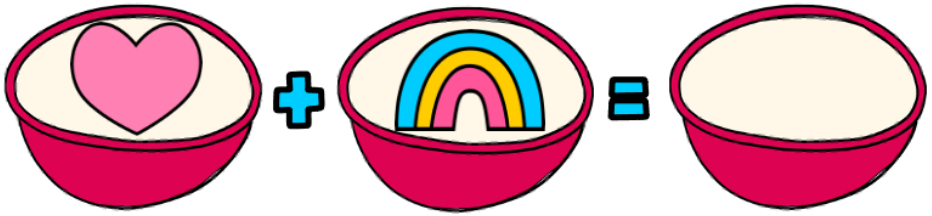

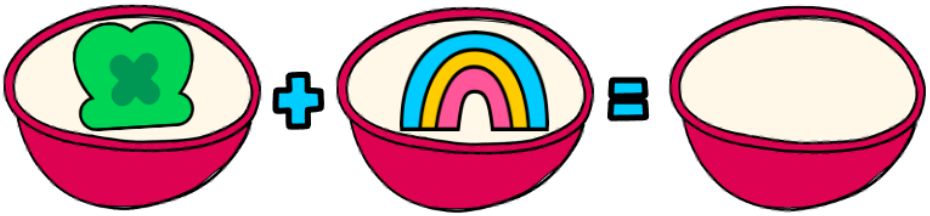

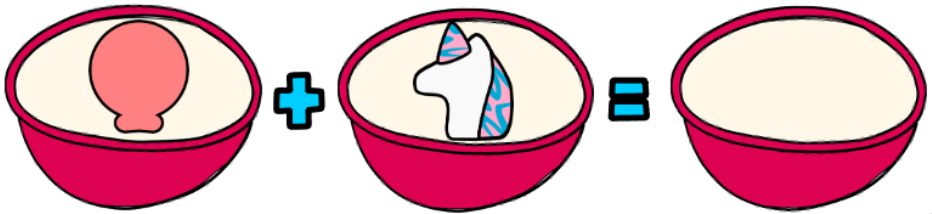

Name: _____

LUCKY charms

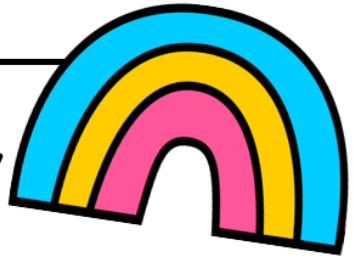

Directions: Complete the chart. Answer the questions using your lucky charms data.

1. How many marshmallows do you have **in all**? _____

2. Which marshmallow do you have the **most** of? _____

3. Which marshmallow do you have the **least** of? _____

4. How many 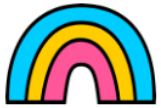 and 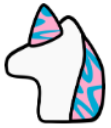 ? _____

5. How many 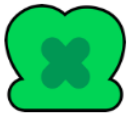 and 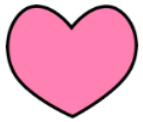 ? _____

Name: _____

LUCKY charms

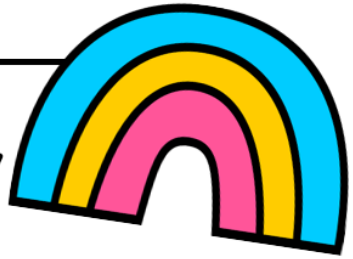

Directions: Complete the tally chart. Answer the questions using your lucky charms data.

1. How many marshmallows do you have **in all**? _____

2. Which marshmallow do you have the **most** of? _____

3. Which marshmallow do you have the **least** of? _____

4. How many 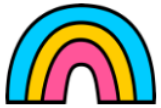 and 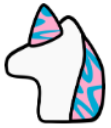 ? _____

5. How many 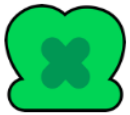 and 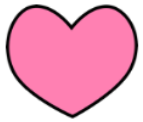 ? _____

THANK YOU!

amazing clipart, fonts, and graphics are from:

Creating 4 the CLASSROOM Clipart

Amy Groesbeck FONTS COMMERCIAL LICENSE

our little world P4 clips trioriginals

TEACHER ERIN online

Thank you so much for purchasing this resource! I truly appreciate your business! Please reach out to me with any questions or concerns! antigmh@nv.ccsd.net

stay CONNECTED

Follow me on Instagram and tag me in your posts!

@creatingforprimary

CREATING for PRIMARY